Math Book 6

Greater Than,
Less Than,
Or Equal To

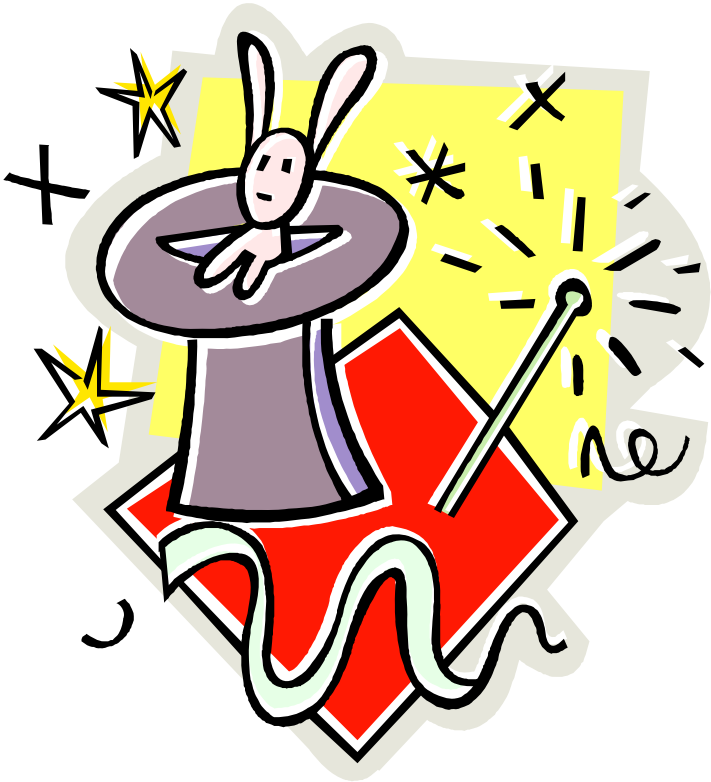

Greater Than, Less Than, or Equal To

Look at the pictures below. Then fill in the box with one of these signs:

> Greater than
< Less Than
= Equal To

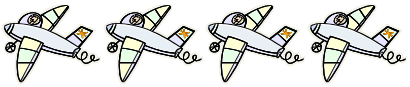		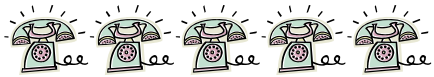
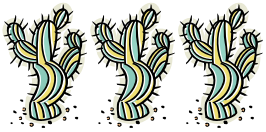		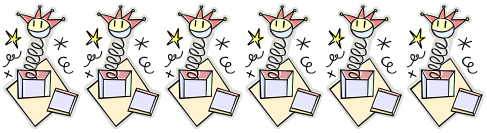
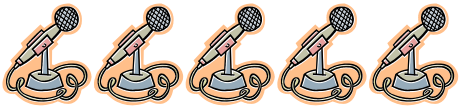		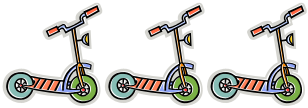
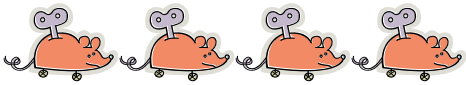		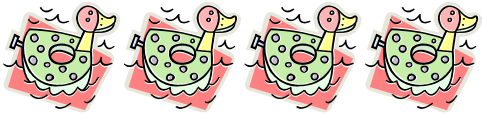
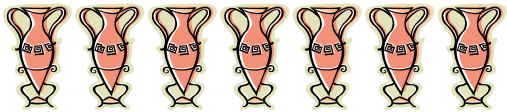		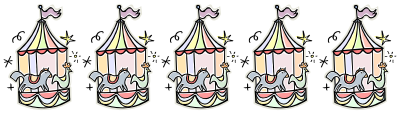
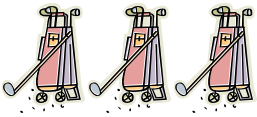		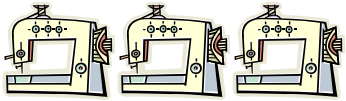
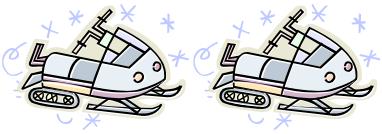		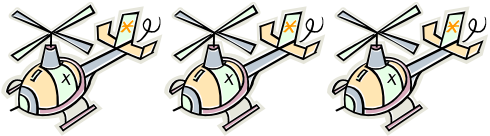
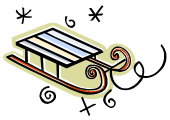		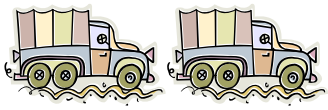
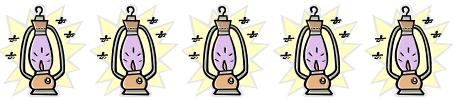		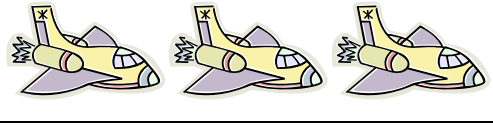

Greater Than, Less Than, or Equal To

Look at the pictures below. Then fill in the box with one of these signs:

> Greater than

< Less Than

= Equal To

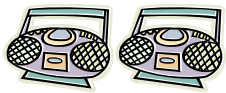		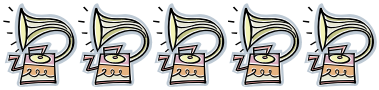
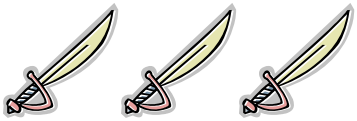		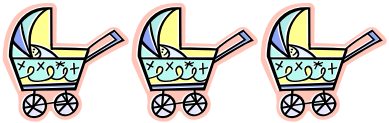
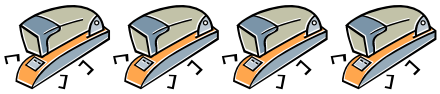		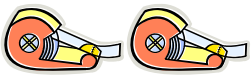
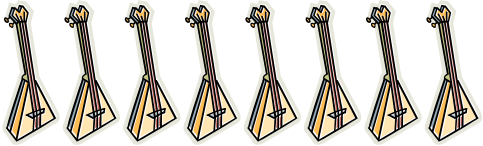		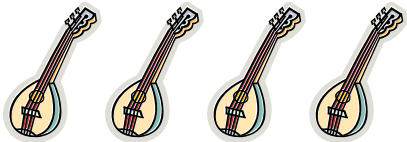
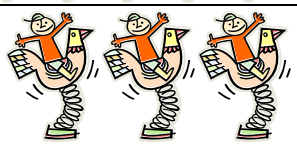		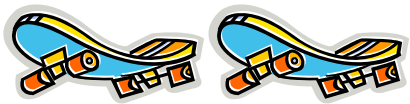
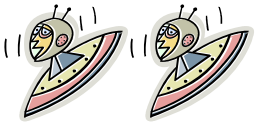		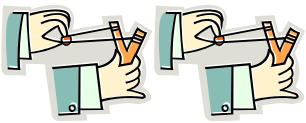
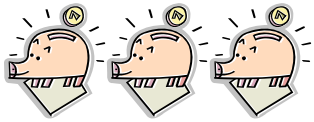		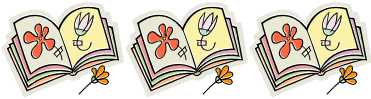
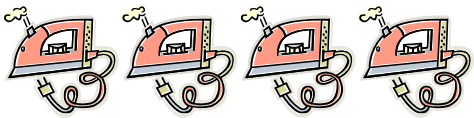		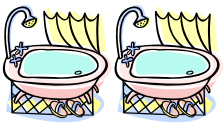
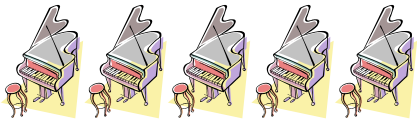		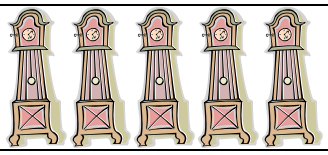

Greater Than, Less Than, or Equal To

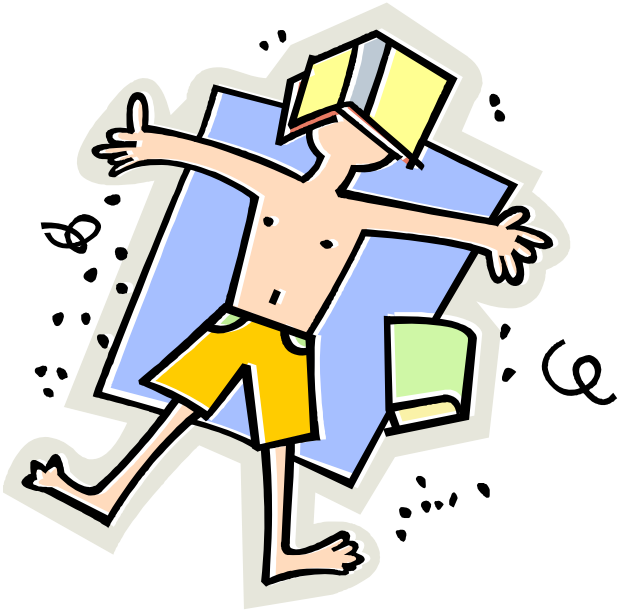

Look at the numbers below. Then fill in the box with one of these signs:

> Greater than
< Less Than
= Equal To

1.	5	☐	3
2.	1	☐	7
3.	8	☐	9
4.	0	☐	4
5.	5	☐	5
6.	2	☐	1
7.	6	☐	8
8.	9	☐	2
9.	3	☐	3
10.	10	☐	6
11.	7	☐	10
12.	4	☐	0

Greater Than, Less Than, or Equal To

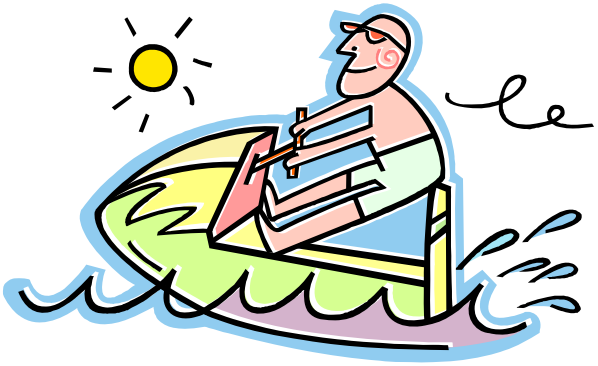

Look at the numbers below. Then fill in the box with one of these signs:

> Greater than
< Less Than
= Equal To

1.	3	☐	4
2.	8	☐	5
3.	2	☐	1
4.	10	☐	3
5.	6	☐	6
6.	1	☐	0
7.	6	☐	2
8.	7	☐	10
9.	0	☐	7
10.	9	☐	9
11.	4	☐	3
12.	5	☐	8

Greater Than, Less Than, or Equal To

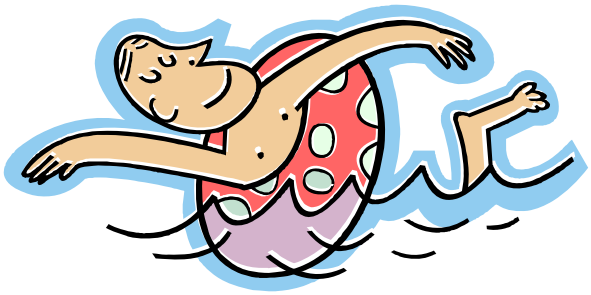

Look at the numbers below. Then fill in the box with one of these signs:

> Greater than
< Less Than
= Equal To

1.	9	☐	15
2.	1	☐	5
3.	11	☐	11
4.	17	☐	16
5.	14	☐	20
6.	6	☐	2
7.	13	☐	17
8.	19	☐	0
9.	4	☐	18
10.	12	☐	3
11.	8	☐	9
12.	10	☐	5

Greater Than, Less Than, or Equal To

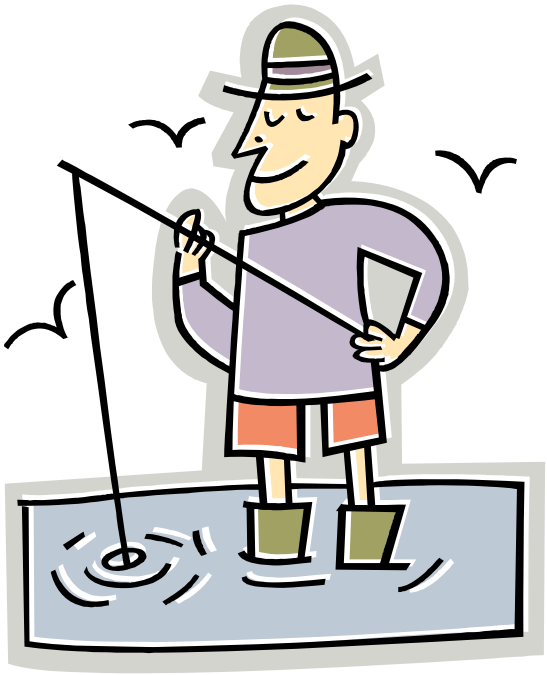

Look at the numbers below. Then fill in the box with one of these signs:

> Greater than
< Less Than
= Equal To

1.	16	☐	9
2.	3	☐	10
3.	4	☐	2
4.	11	☐	11
5.	8	☐	15
6.	17	☐	5
7.	1	☐	6
8.	12	☐	12
9.	13	☐	18
10.	6	☐	9
11.	19	☐	7
12.	20	☐	14

Greater Than, Less Than, or Equal To

Look at the equations below. First you must complete the addition or subtraction problem. Then fill in the box with one of these signs:

> Greater than
< Less Than
= Equal To

1.	4 + 3	☐	5 + 1
2.	7 – 3	☐	4 – 1
3.	8 + 2	☐	3 + 6
4.	5 – 1	☐	3 + 1
5.	5 + 0	☐	9 – 7
6.	7 – 6	☐	10 – 3
7.	4 + 8	☐	8 + 3
8.	9 – 4	☐	7 – 2
9.	1 + 0	☐	9 – 8
10.	7 – 3	☐	5 + 2
11.	2 + 8	☐	4 – 4
12.	9 – 5	☐	6 - 0

Greater Than, Less Than, or Equal To

Look at the equations below. First you must complete the addition or subtraction problem. Then fill in the box with one of these signs:

> Greater than
< Less Than
= Equal To

1.	10 + 3	☐	15 + 2
2.	17 – 5	☐	14 – 4
3.	8 + 12	☐	3 + 16
4.	11 – 2	☐	7 + 2
5.	13 + 0	☐	9 – 7
6.	17 – 6	☐	10 – 3
7.	3 + 8	☐	8 + 13
8.	14 - 7	☐	20 - 7
9.	11 + 0	☐	9 – 8
10.	6 – 3	☐	15 + 2
11.	2 + 18	☐	6 – 4
12.	19 – 5	☐	17 - 10

Greater Than, Less Than, or Equal To

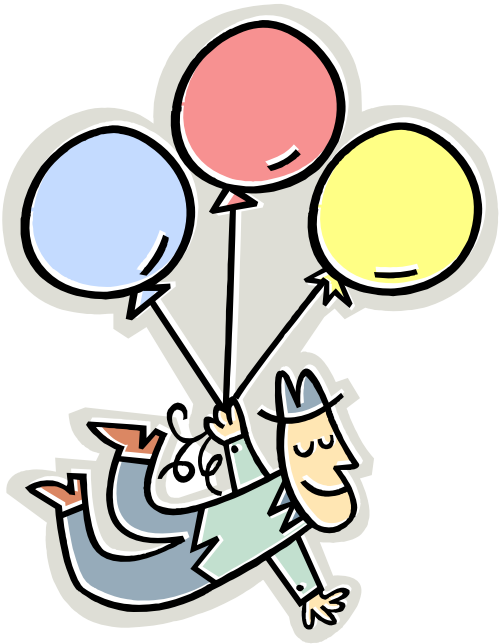

Look at the numbers below. Then fill in the box with one of these signs:

> Greater than
< Less Than
= Equal To

1.	105	☐	78
2.	56	☐	58
3.	25	☐	23
4.	19	☐	19
5.	100	☐	72
6.	64	☐	34
7.	91	☐	29
8.	58	☐	85
9.	99	☐	0
10.	23	☐	23
11.	10	☐	54
12.	12	☐	92

Greater Than

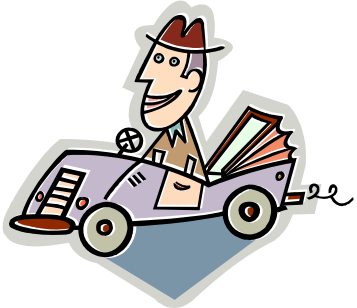

Circle the largest number in each box.

12 15 18 20 11 14	9 5 4 2 7 8	11 9 6 13 8 0
3 6 9 4 7 1	16 13 17 15 12 19	0 4 6 3 5 2
14 16 18 13 12 17	5 6 8 0 1 4	13 15 11 10 12 14
2 0 3 1 4 5	11 15 12 16 10 9	8 12 10 13 6 9
21 25 30 15 32 28	31 35 39 42 40 21	44 12 34 28 33 41
51 45 52 60 35 29	48 54 55 37 53 35	61 49 62 55 67 66

Less Than

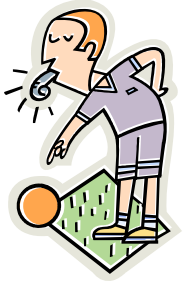

Circle the smallest number in each box.

12 15 18 20 11 14	9 5 4 2 7 8	11 9 6 13 8 2
3 6 9 4 7 10	16 13 17 15 12 19	1 4 6 3 5 2
14 16 18 13 12 17	5 6 8 0 1 4	13 15 11 10 12 14
2 9 3 1 4 5	11 15 12 16 10 9	8 12 10 13 6 9
21 25 30 15 32 28	31 35 39 42 40 21	44 12 34 28 33 41
51 45 52 60 35 29	48 54 55 37 53 35	61 49 62 55 67 66

BRAIN TEASERS

1. What number is one less than 30?
   a. 31
   b. 29
   c. 20

2. What number is one less than 54?
   a. 53
   b. 55
   c. 52

3. Which set is greater than 15?

   a. ✱ ✱ ✱ ✱ ✱ ✱ ✱ ✱ ✱ ✱ ✱ ✱

   b. ✦ ✦ ✦ ✦ ✦ ✦

   c. ● ● ● ● ● ● ● ● ● ● ● ● ● ● ● ●

4. What number is one greater than 78?
   a. 77
   b. 79
   c. 80

5. Which set is equal to 10?

   a. ✂ ✂ ✂ ✂ ✂ ✂ ✂

   b. 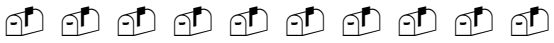

   c. 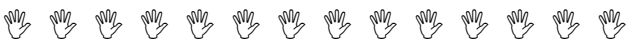

6. Which number is less than 55?
   a. 90
   b. 60
   c. 51
   d. 55

BRAIN TEASERS

1.

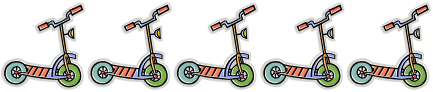

These scooters are in a set. Which other set has an equal number in it as the set of scooters?

a. 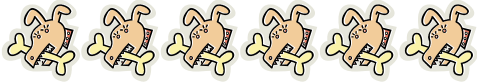

b. 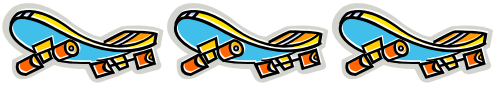

c. 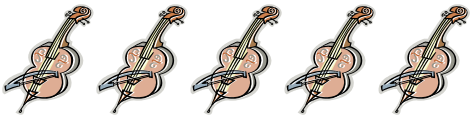

2. What number is greater than 80?
   a. 49
   b. 83
   c. 78

3.

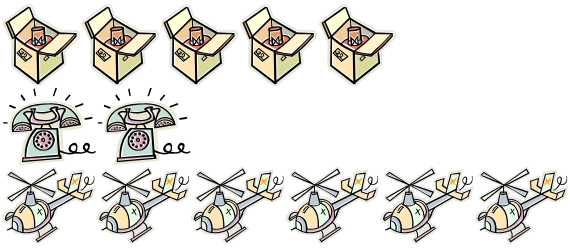

Which set has the least amount of items?

a. 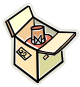

b. 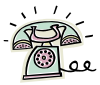

c. 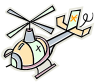

TEST

Greater Than, Less Than and Equal To

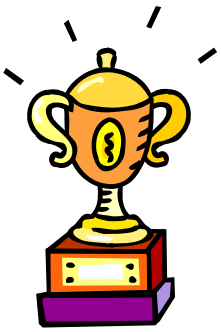

Look at the numbers below. Then fill in the box with one of these signs:

> Greater than
< Less Than
= Equal To

22	☐	78	33	☐	18	13	☐	87
24	☐	92	7	☐	75	92	☐	54
50	☐	3	23	☐	8	100	☐	76
51	☐	12	24	☐	55	50	☐	31
61	☐	9	84	☐	89	34	☐	44
68	☐	13	22	☐	2	29	☐	42

YOU DID IT!
You completed "Greater Than, Less Than" Way to Go!